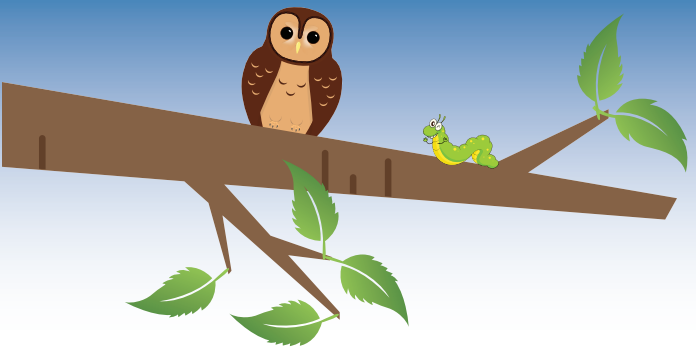

2023

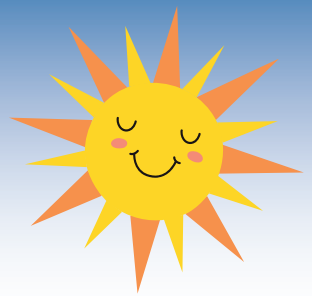

Badeball 3.–5. trinn

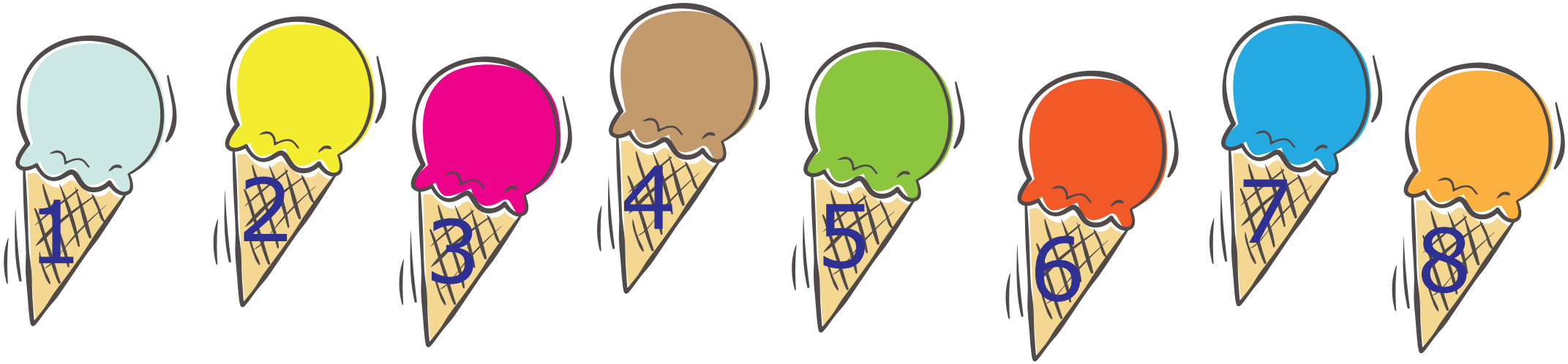

Løsningsord: ___ ___ ___ ___ ___ ___ ___ ___

Matematikk.org
MATEMATIKKSENTERET
Nasjonalt senter for matematikk i opplæringen
arcol
OFFSHORE NORGE

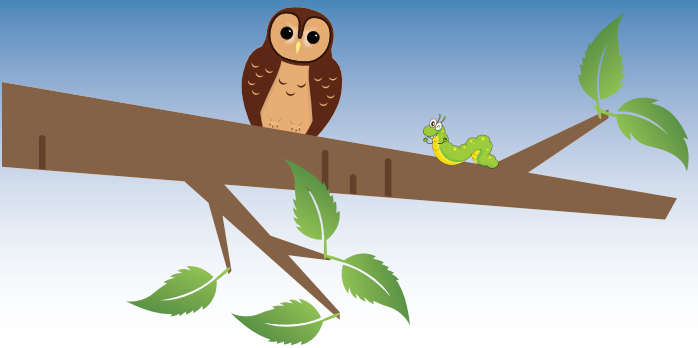

Oppgave 1

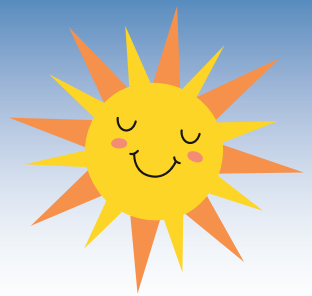

I hvert hus er summen av tallene 20.
Noen tall mangler.

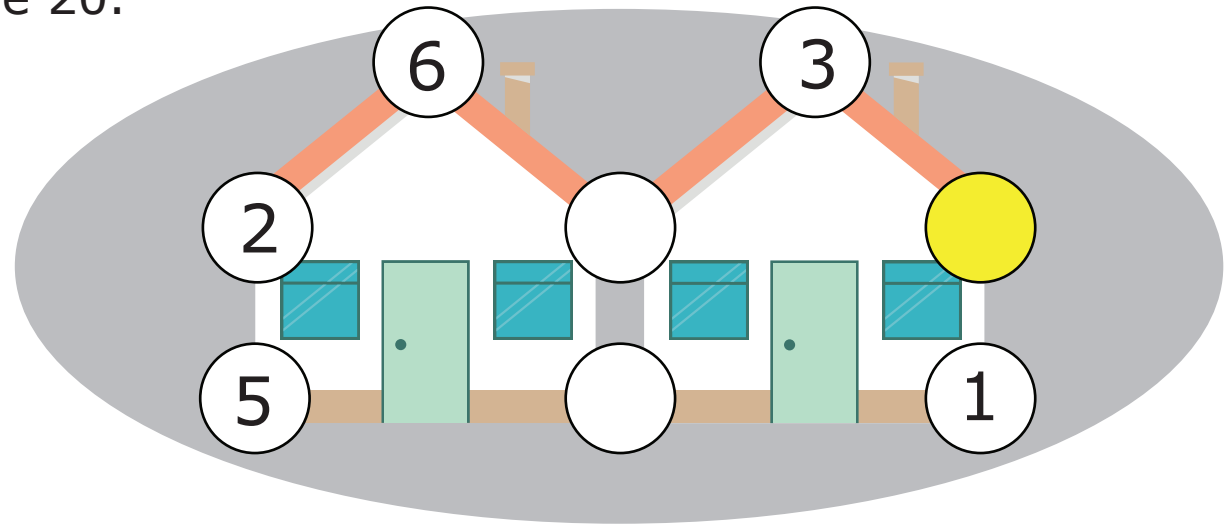

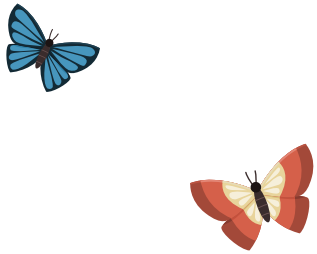

Hvilket tall må stå i den gule sirkelen?

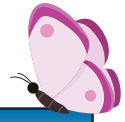

3	4	7	9	16
R	S	D	L	B

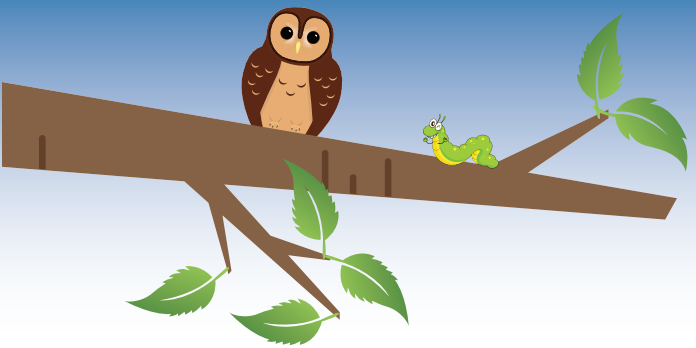

Oppgave 2

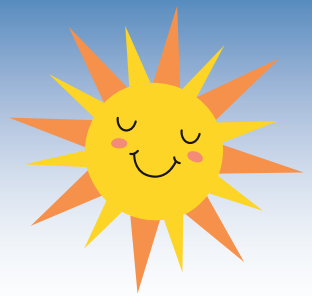

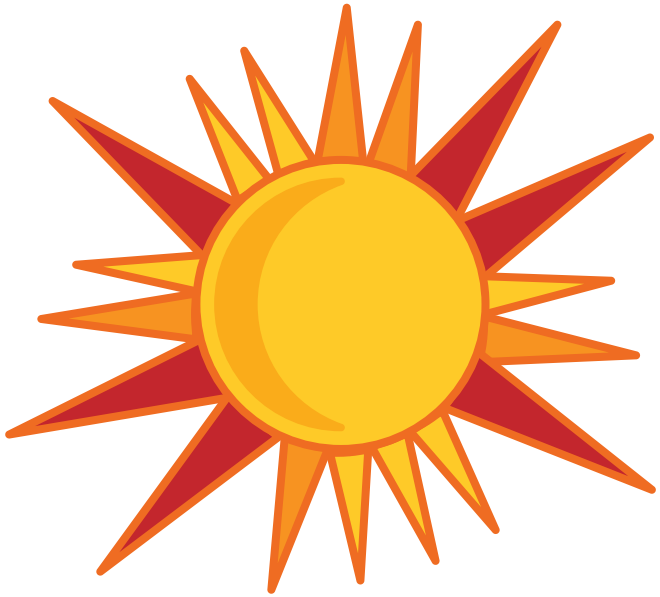

Hvilket bilde er en del av sola?

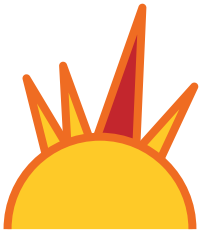

O

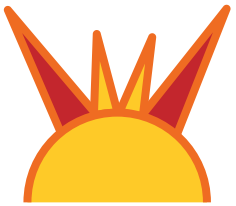

G

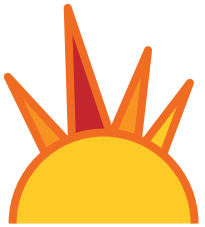

M

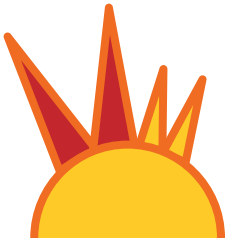

L

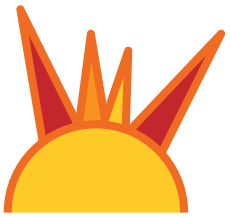

Ø

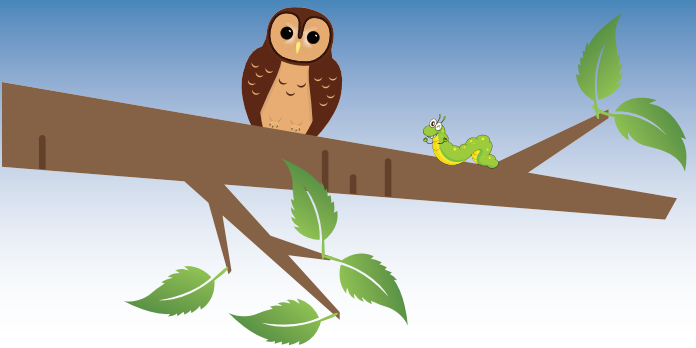

Oppgave 3

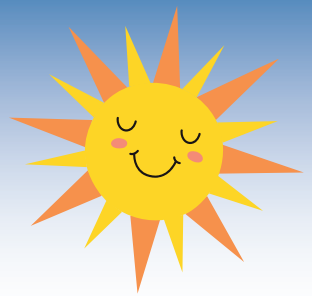

Like figurer står for samme tall.

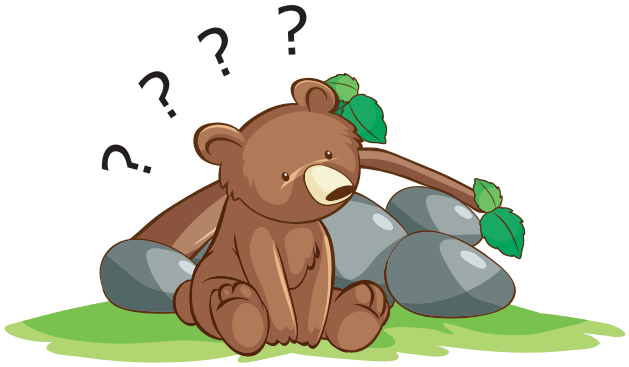

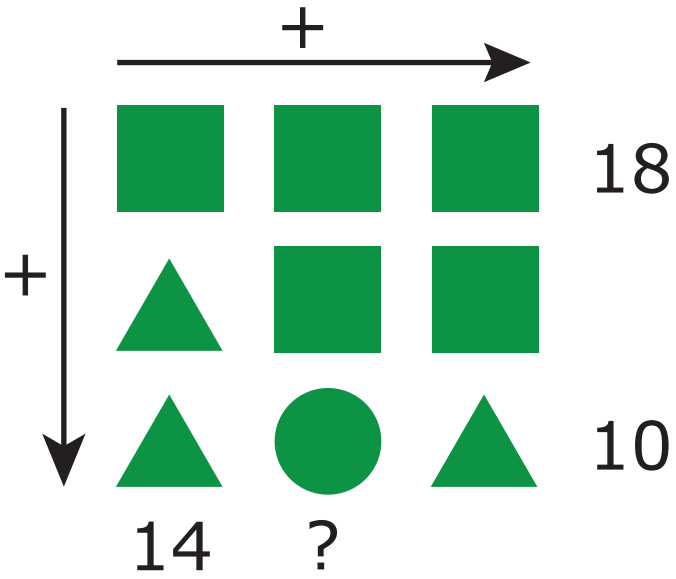

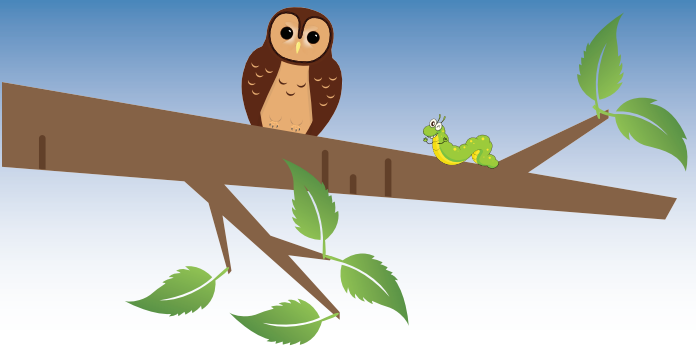

Hvilket tall må stå på plassen til spørsmålstegnet?

2	6	10	14	16
K	T	N	V	A

Oppgave 4

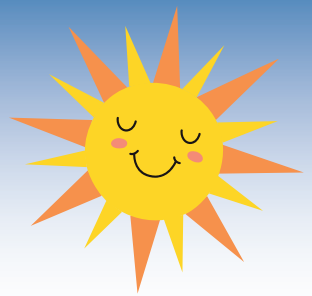

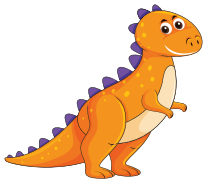

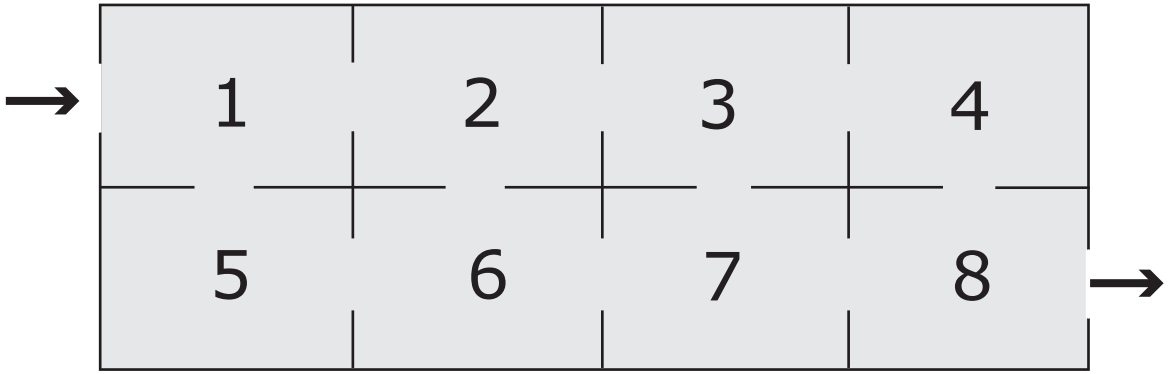

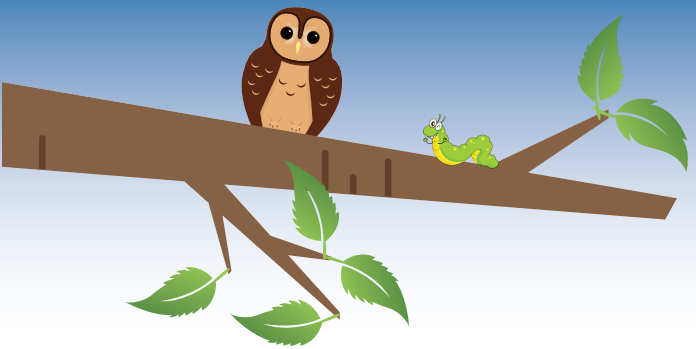

Dino skal gå gjennom et hus med mange rom.
Han kan gå innom hvert rom bare én gang.
Dino legger sammen tallene i hvert av rommene han går innom.

Hvor stor er den største summen Dino kan få?

27	29	32	34	36
I	M	B	E	S

Oppgave 5

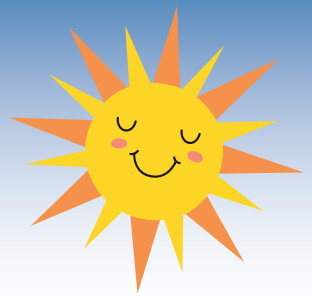

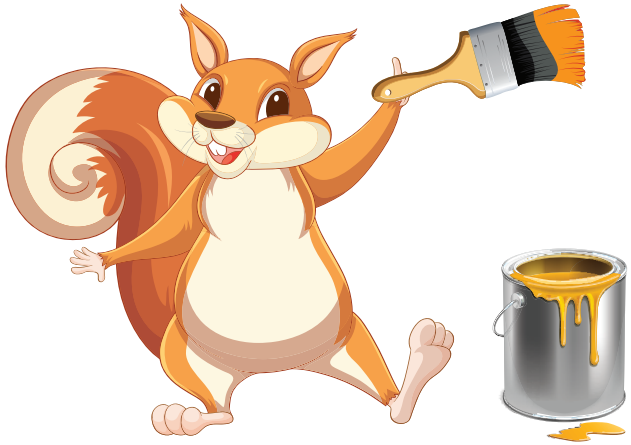

Hvilket bilde har det største fargelagte området?

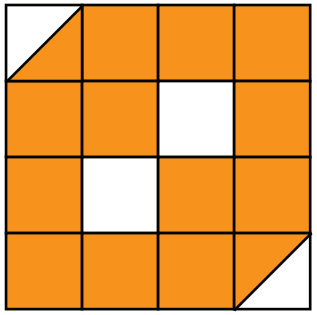

T

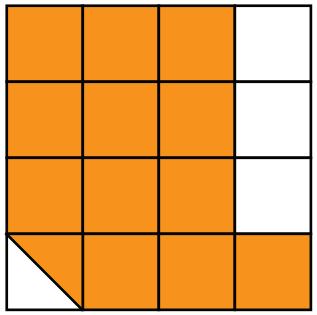

P

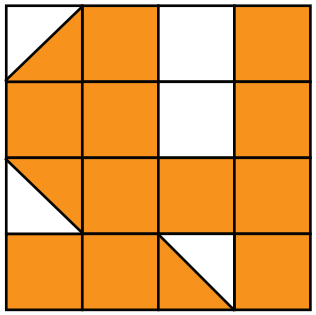

J

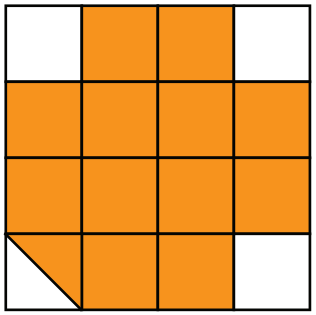

H

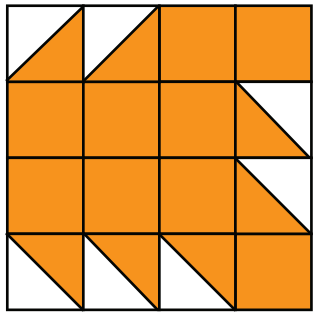

O

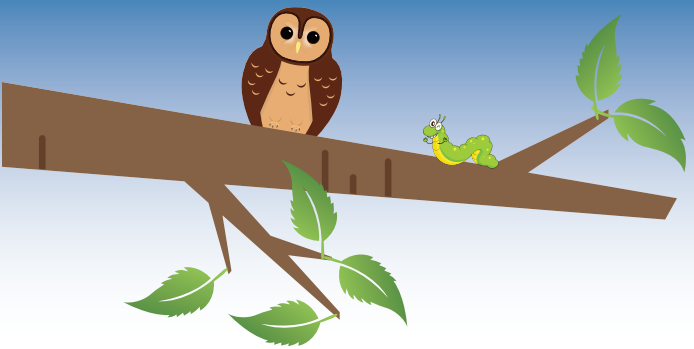

Oppgave 6

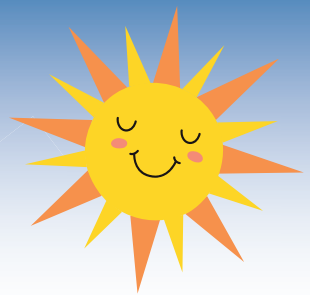

Lilly kaster piler på ballonger.
Når hun treffer en ballong,
får hun så mange poeng som det står på ballongen.

Lilly fikk 30 poeng.

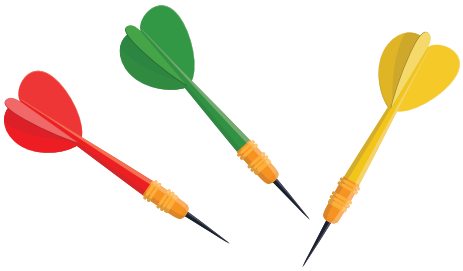

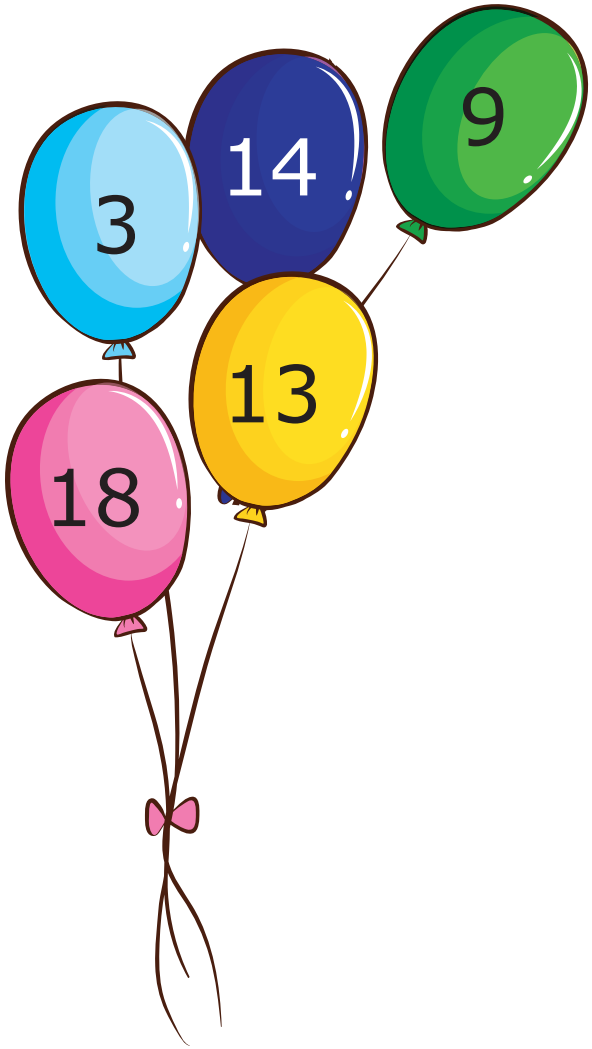

Hvilken ballong kan vi være sikre på at Lilly traff?

3	9	13	14	18
A	E	R	D	U

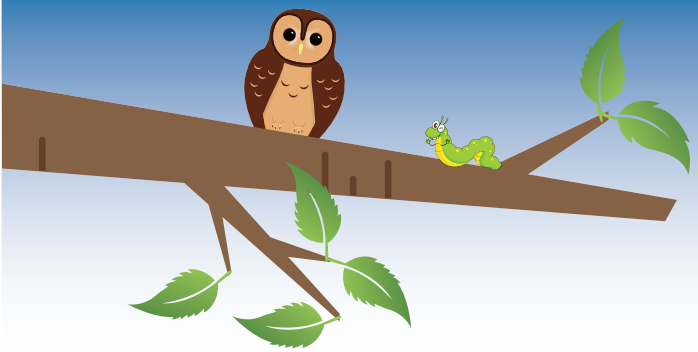

Oppgave 7

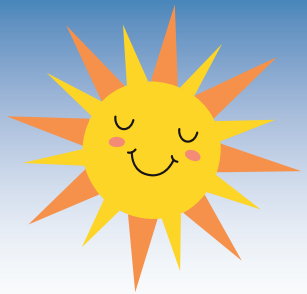

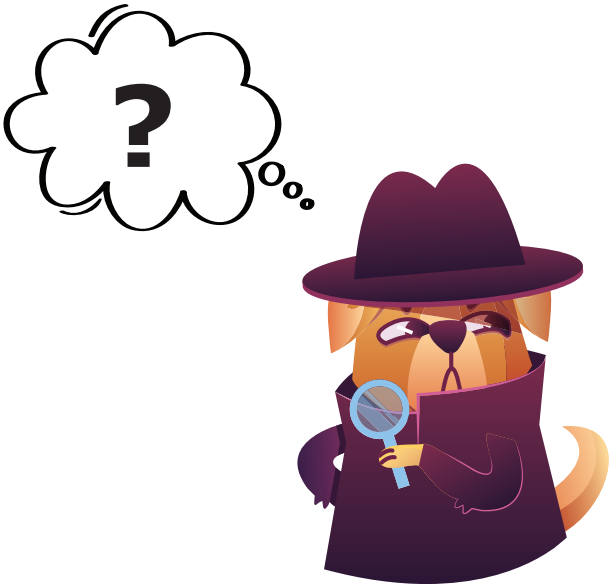

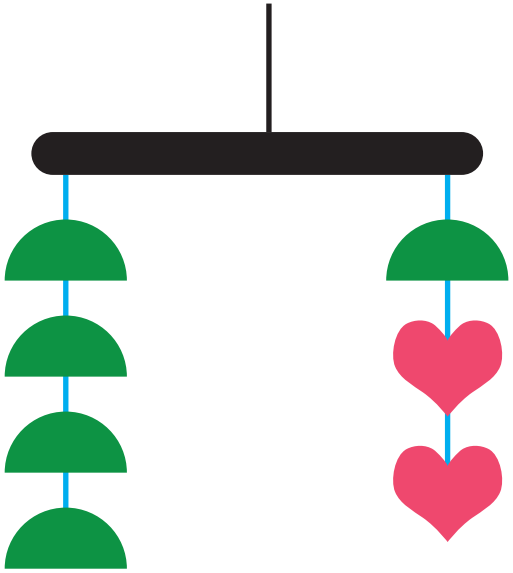

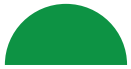 = **6**

Hvor mye veier 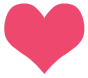 **?**

6	9	12	18	24
G	N	P	S	Y

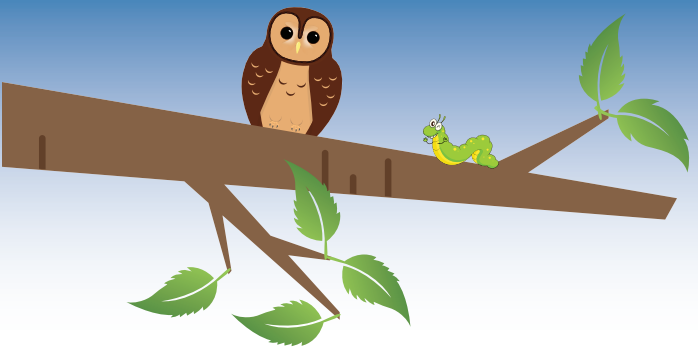

Oppgave 8

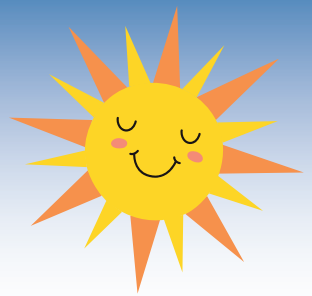

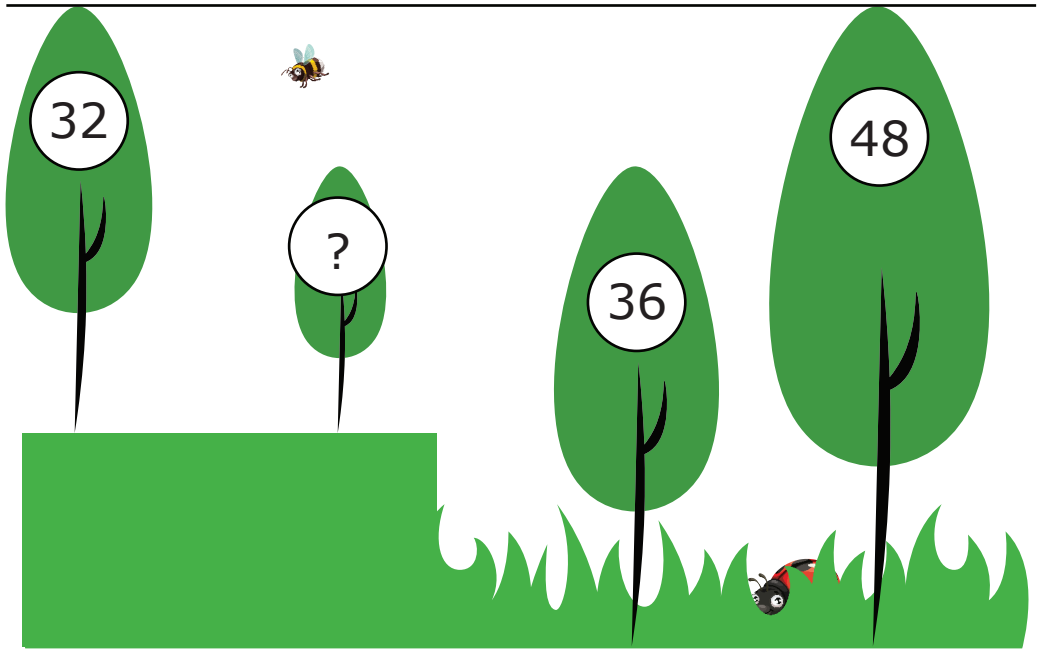

I hagen står det fire trær.

Tallet på hvert tre
viser høyden til treet.

Hvor høyt er det korteste treet?

12	16	20	22
D	V	N	O